Cosmo School

Home Assignment
Science
Class-7

1. **Answer the following questions in one word/sentence (Each question carries one *):**
   i. Write down the full form of DNA.
   ii. Which gas is fixed into the soil with the help of bacteria?
   iii. What do you mean by "Saprophytic Fungi"?
   iv. Which elements can be found from marine algae?
   v. How much water does protoplasm contain?
   vi. Which organelle is called the power house of the cell?
   vii. What type of tissue is blood?
   viii. Receiving impulses is the function of which tissue?
   ix. What is pneumatophor ?
   x. What is the function of the eyes of a potato?
   xi. Give an example of a tree that has leaf spine.
   xii. Write down one difference between Atom and Molecule.
   xiii. Define "Symbol" and "Formulae".
   xiv. If an atom has 11 electrons and its atomic mass is 23, what will be the proton and neutron numbers?
   xv. Define Atomic Energy with example.
   xvi. Give an example of transforming sound energy to electrical energy.
   xvii. What do you mean by "Alternative Source Of Energy"?
   xviii. If you(on land) and your friend (under water) are at same distance from the vibrating plate, who will hear the sound at first?
   xix. What is the velocity of sound in the air?
   xx. What is the elaboration of CFC?

2. Answer the following creative questions:

i.

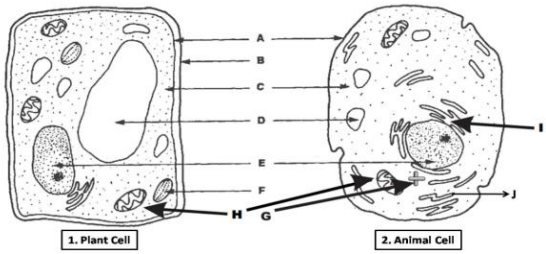

a) What is karyolymph? *
b) Write down the functions of the permanent tissue of a plant. **
c) Discuss the differences between the above two figures. ***
d) Above mentioned "H' and "G" are very important for living body. Explain it. ****

ii.

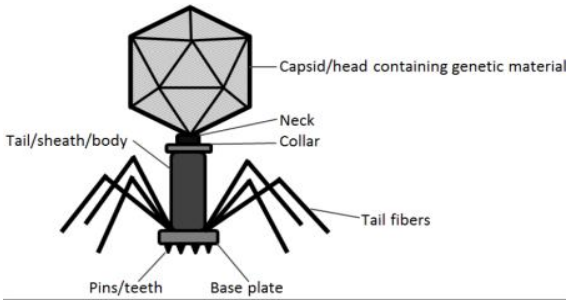

a) What is Virus? *
b) Why is it called **"True Parasite"**? **
c) Write down the properties of Virus and mention two animal and two plant diseases that are caused by virus. ***
d) How can you differentiate the above figure from a bacteria? Explain in your own words. ****

iii.

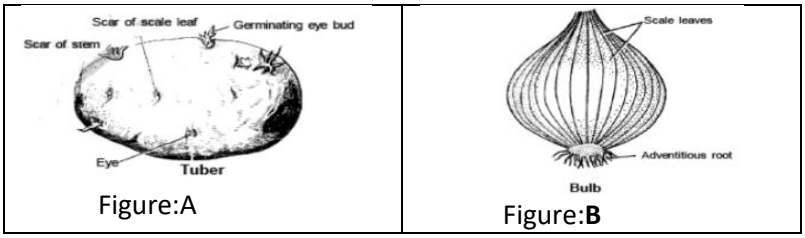

a) What type of roots swell up irregularly? *
b) How can you differentiate phylloclades from thorns? **
c) Describe the morphology of A and B. ***
d) Evaluate the importance of A and B in our national economy. ****

Prepared by : Sharmin Akter Tripty